NAME: HONORS CHEMISTRY

SECTION: Alkane Nomenclature Practice

Name the following branched alkanes.

Molecule	Name
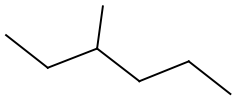	
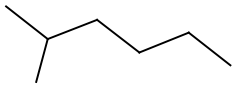	
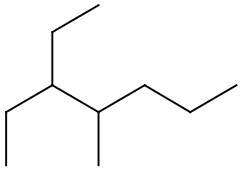	
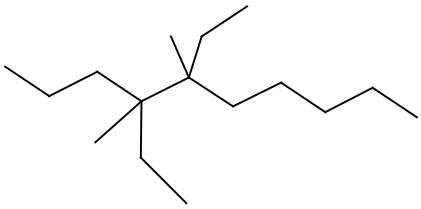	

Draw structures for the following branched alkanes.

Name	Structure
4-ethyloctane	
2-methylnonane	
3,3-dimethylpentane	
3-ethyl-2-methyldecane	